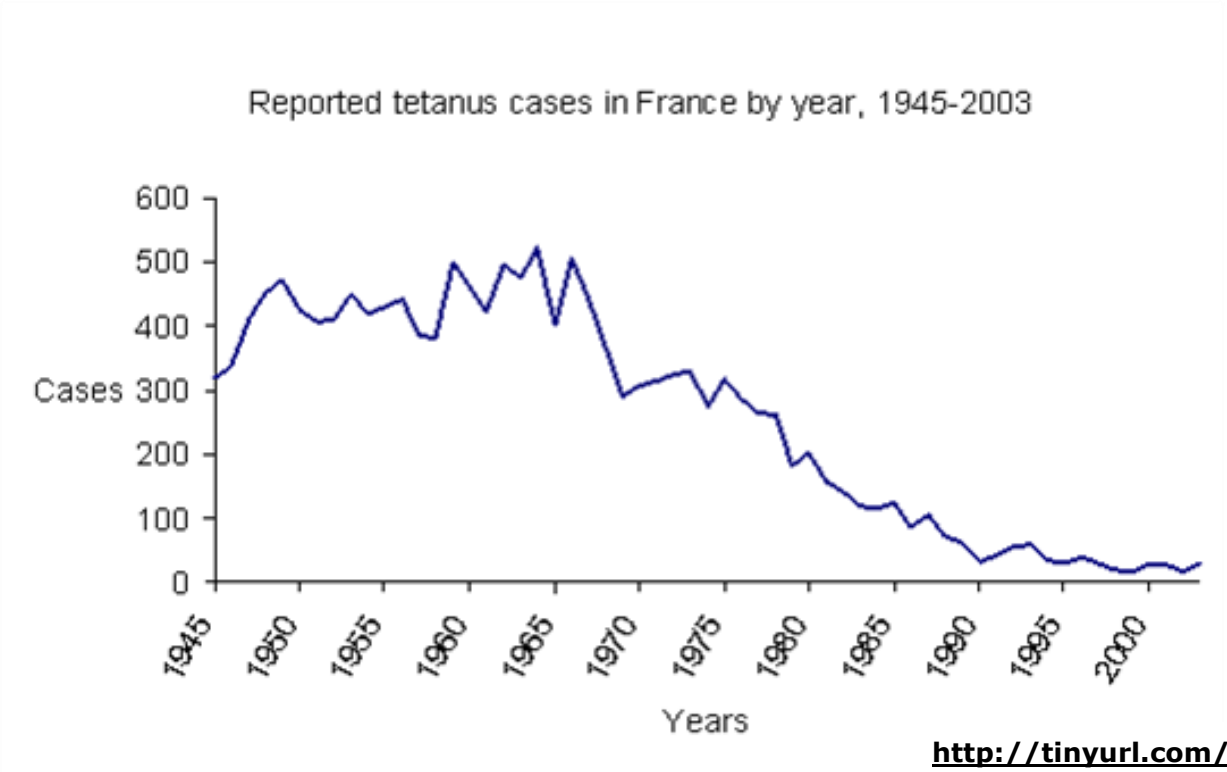

http://tinyurl.com/c6pkxt

1.

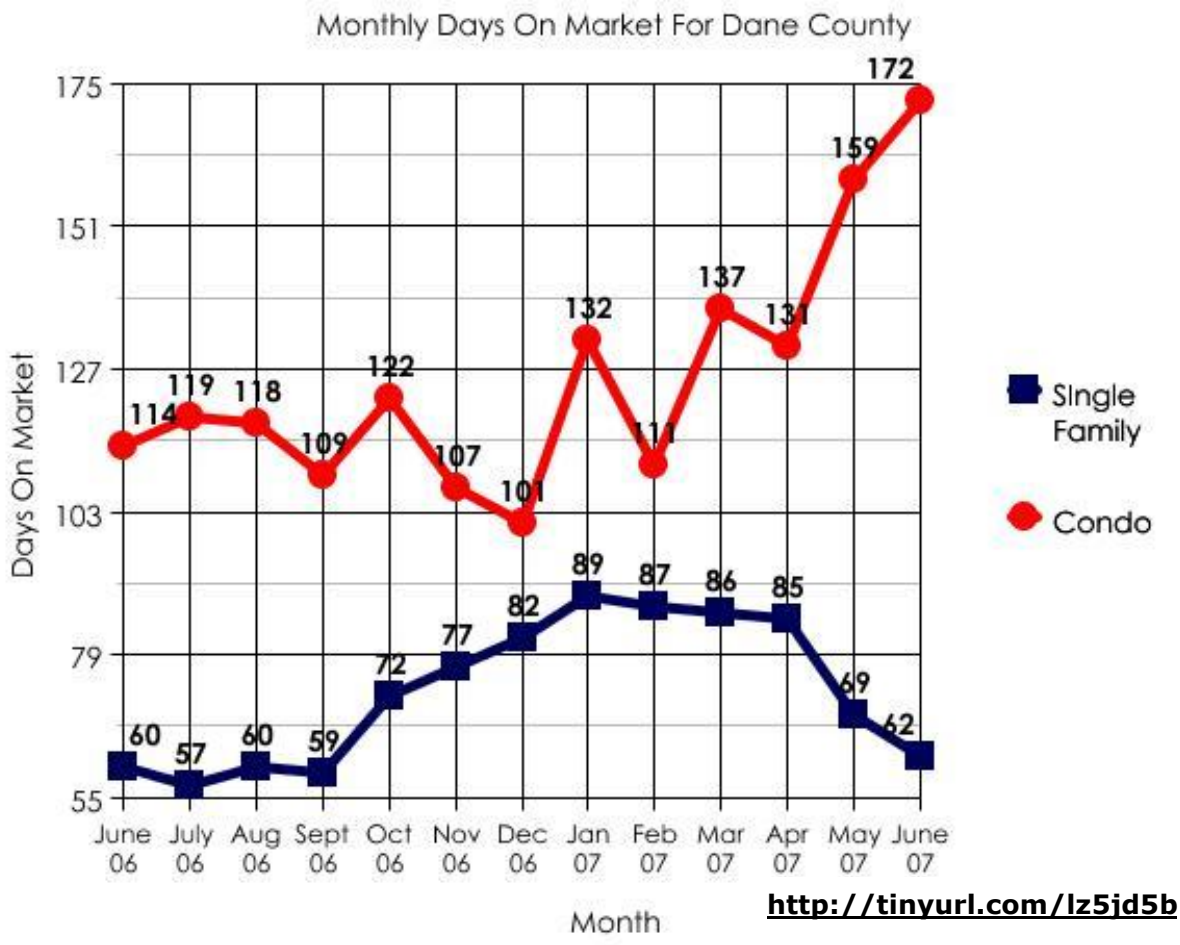

According to the graph, approximately how many cases of tetanus were reported in France in 1975?

2. Calculate the difference in the number of cases of tetanus from 1945 to 2000.

3. What do you think could have caused the change in reported number of tetanus cases from 1945-2003?

http://tinyurl.com/lz5jd5b

1.

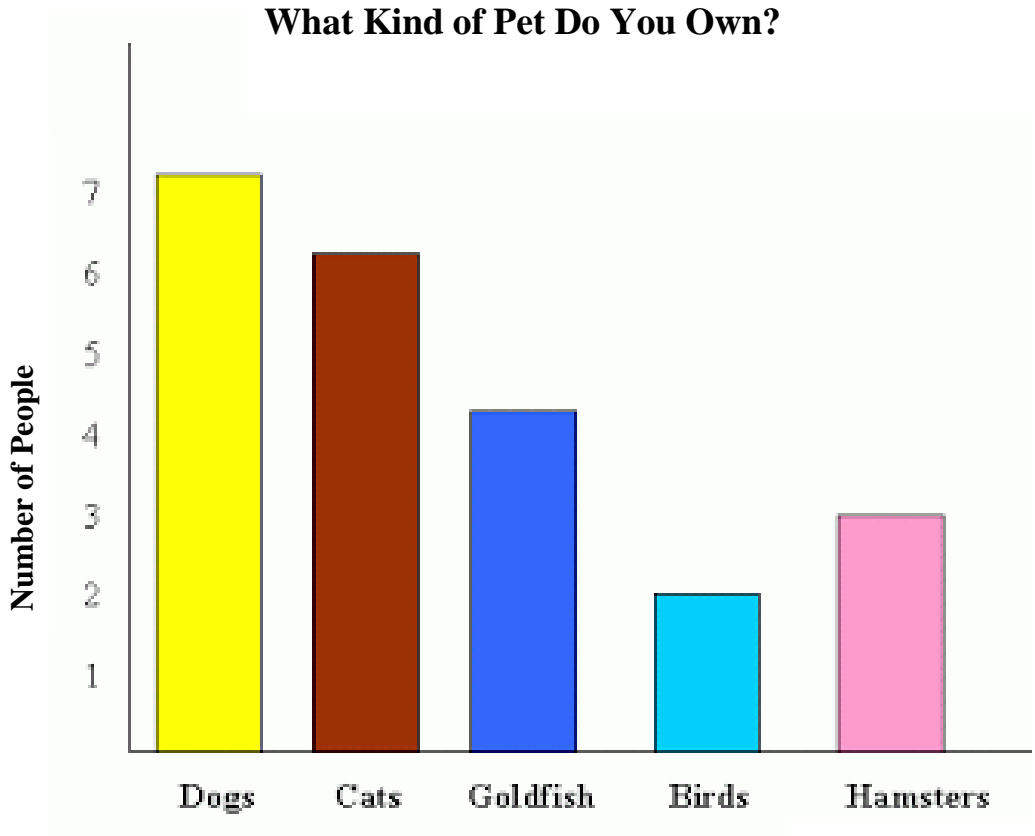

What is the difference in the number of days on the market between condos and single family homes in January 2007?

2. Why are the two lines different colors?

3. What is the difference in the HIGHEST number of days single family homes were on the market to the LOWEST number of days single family homes were on the market.

4. What is recorded on the X -axis? What is recorded on the Y-axis?

https://tinyurl.com/pcwrf2b

1.

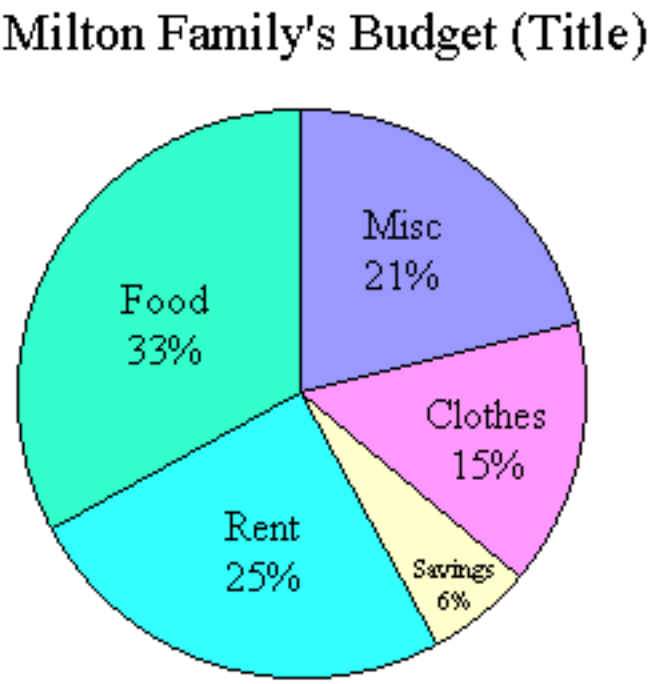

How many people own cats? How many people own hamsters?

2. What could be a different title for this graph?

3. Why was a bar graph used and not a line graph?

4. What is the total number of people that were asked if they owned a pet?

http://tinyurl.com/kwlk99d

1. What is the total percentage of all of the Milton's family budget?

2. What percentage do clothes, rent, and food count for of the Milton's family budget?

3. If the Milton family's total budget is $1000, how much money have they allotted for clothes?